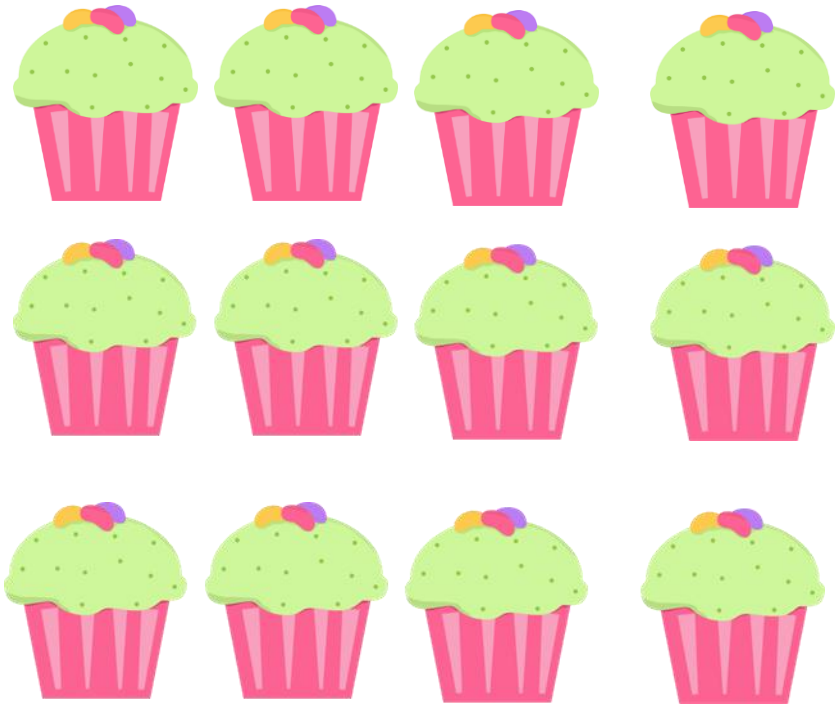

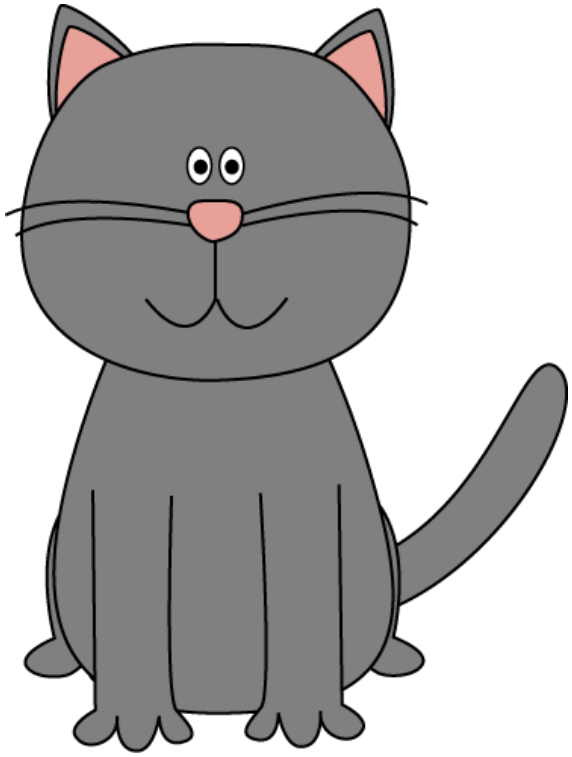

Maman a laissé 12 cupcakes sur la table .

Minou en mange 3 .

Combien de cupcakes reste-t-il à l’arrivée de maman ?

avant 12

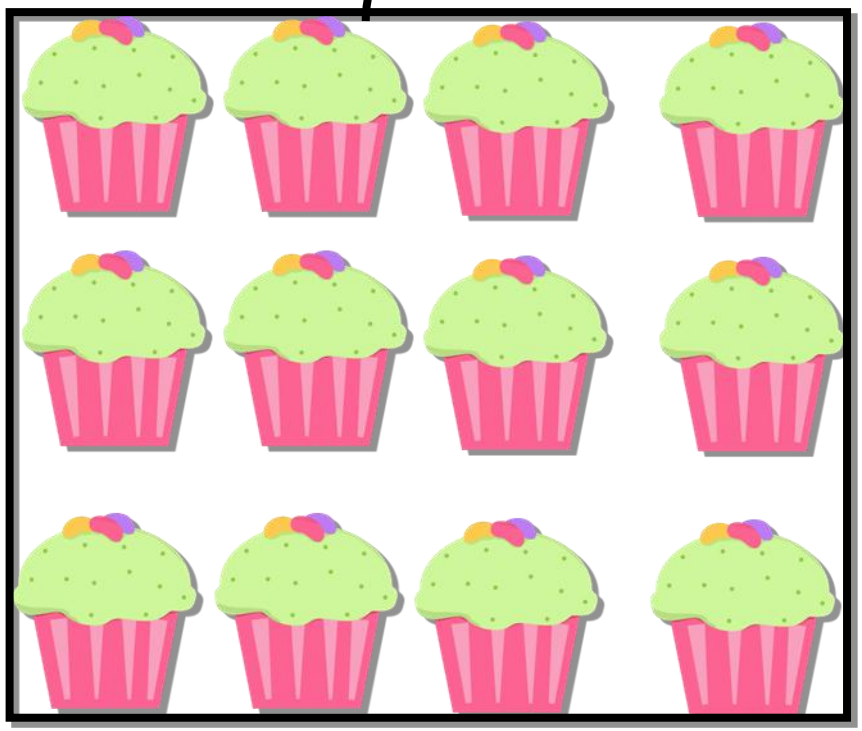

- 3

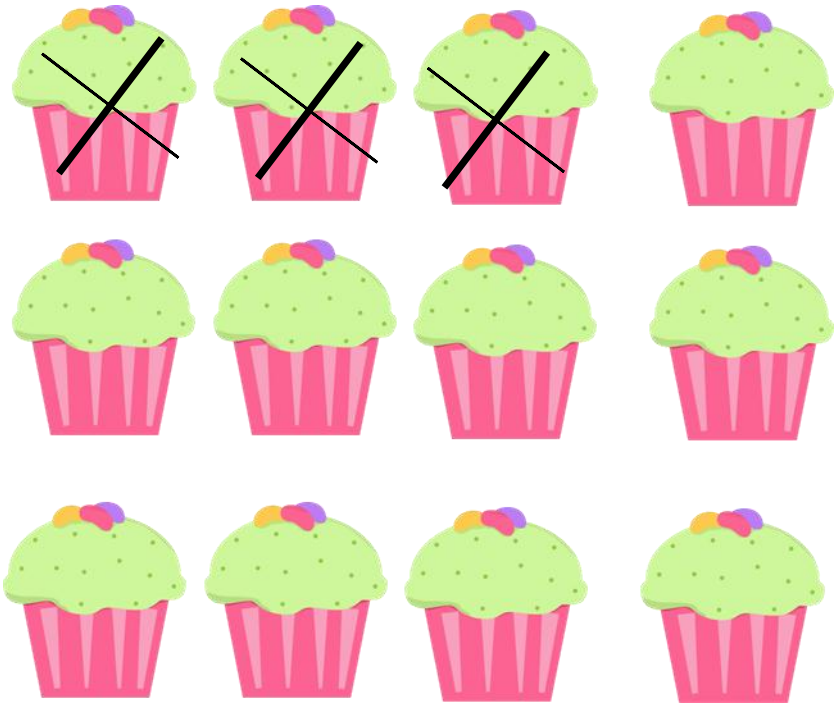

12 - 3 = 9

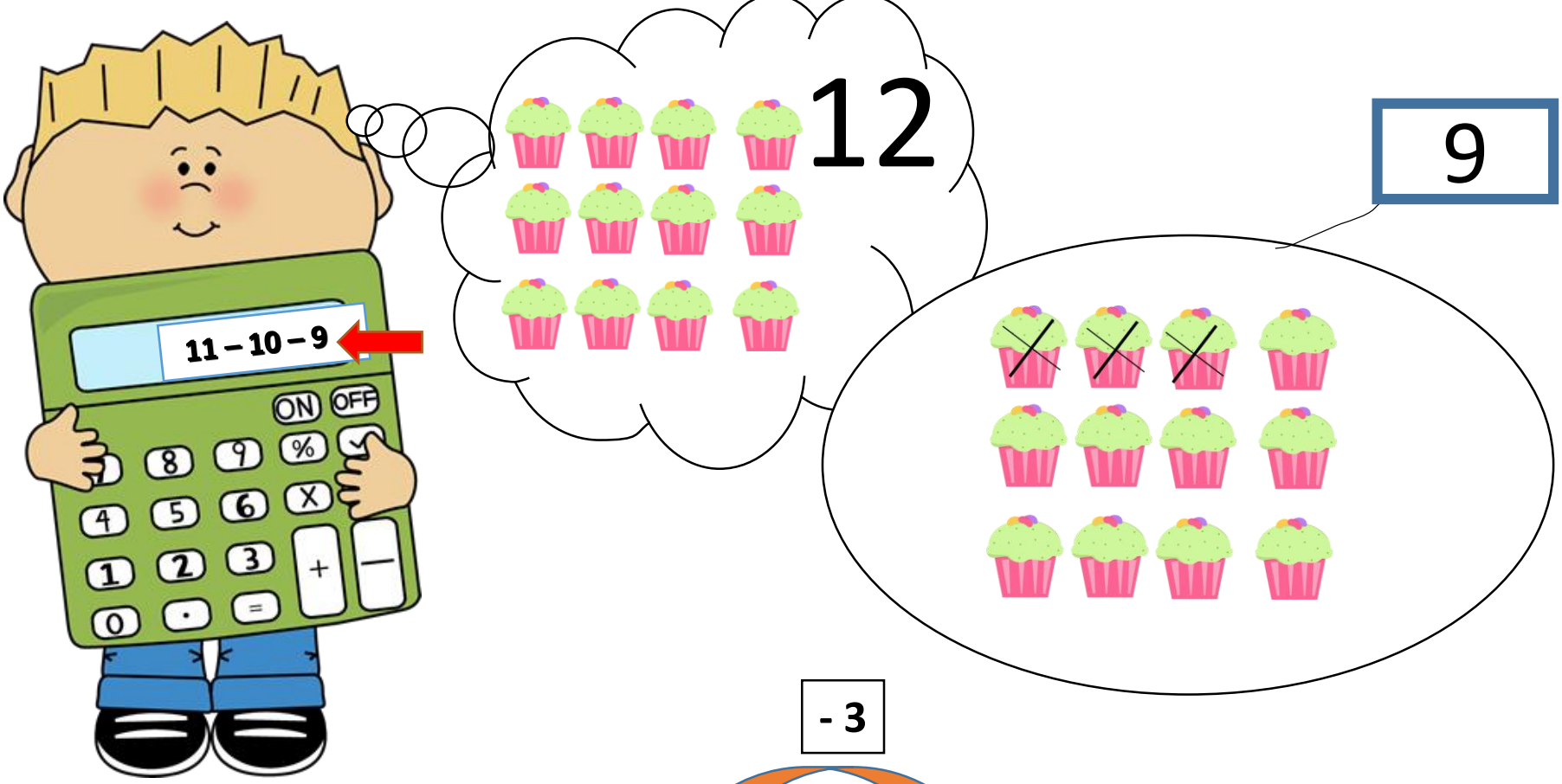

3	4	5	6	7	8	9	10	11	12	13	14	15	16	17

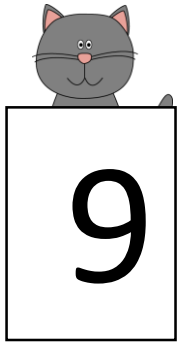

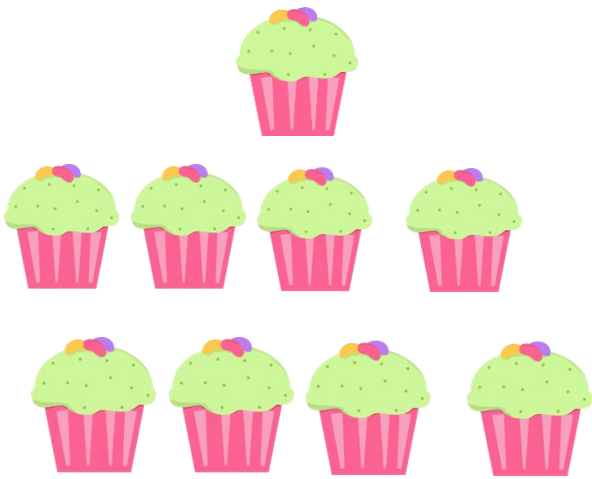

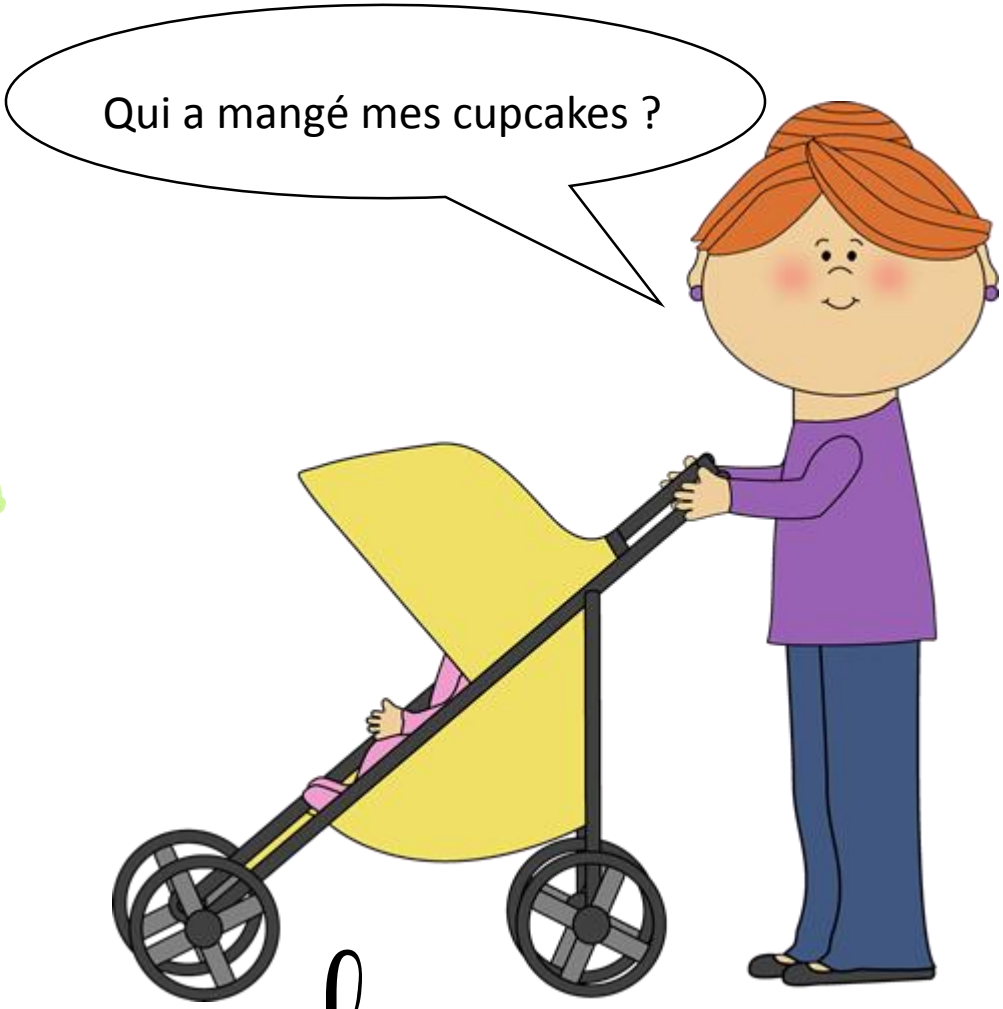

Il reste 9 cupcakes.