Maman a 4 fleurs dans un vase .

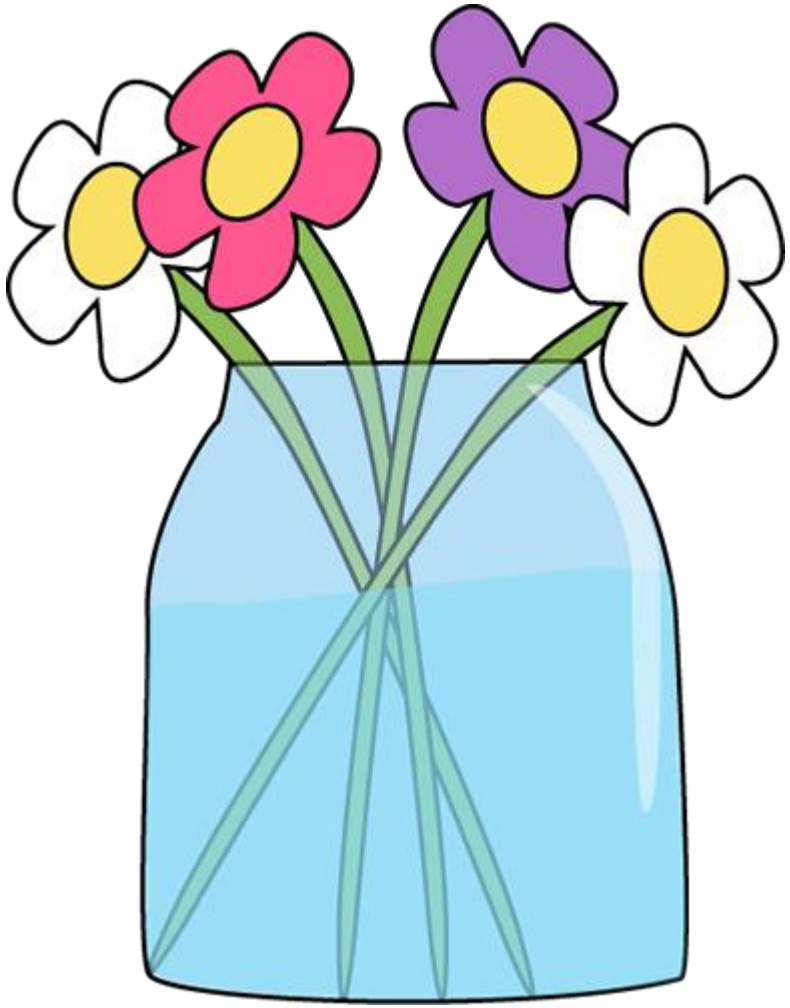

Jeanne offre 6 fleurs à maman .

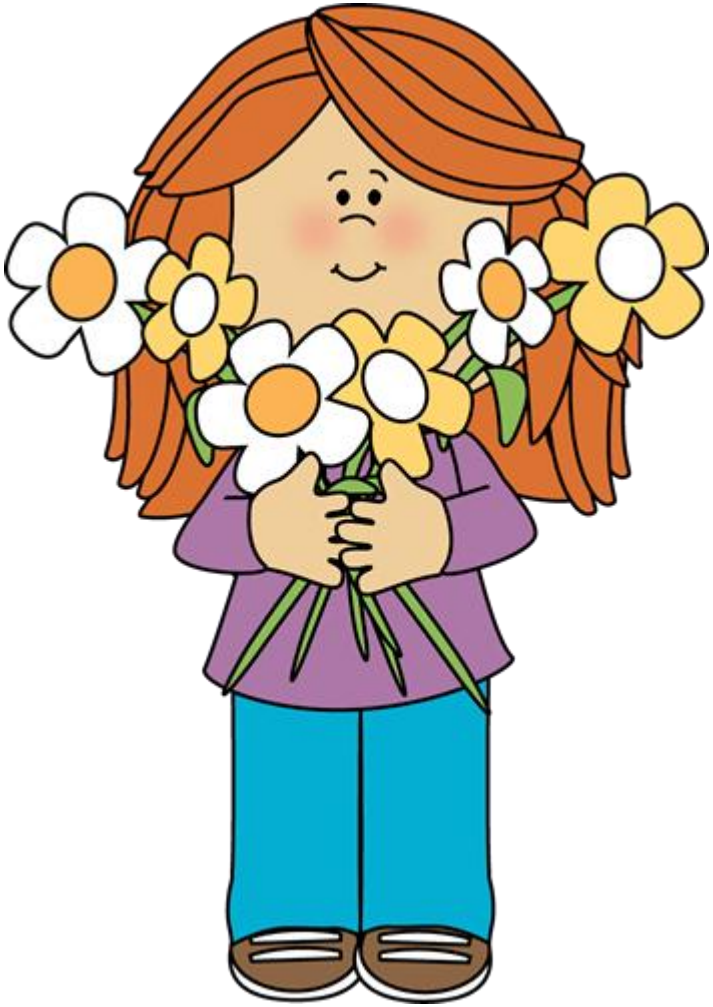

Combien maman a – t- elle de fleurs maintenant ?

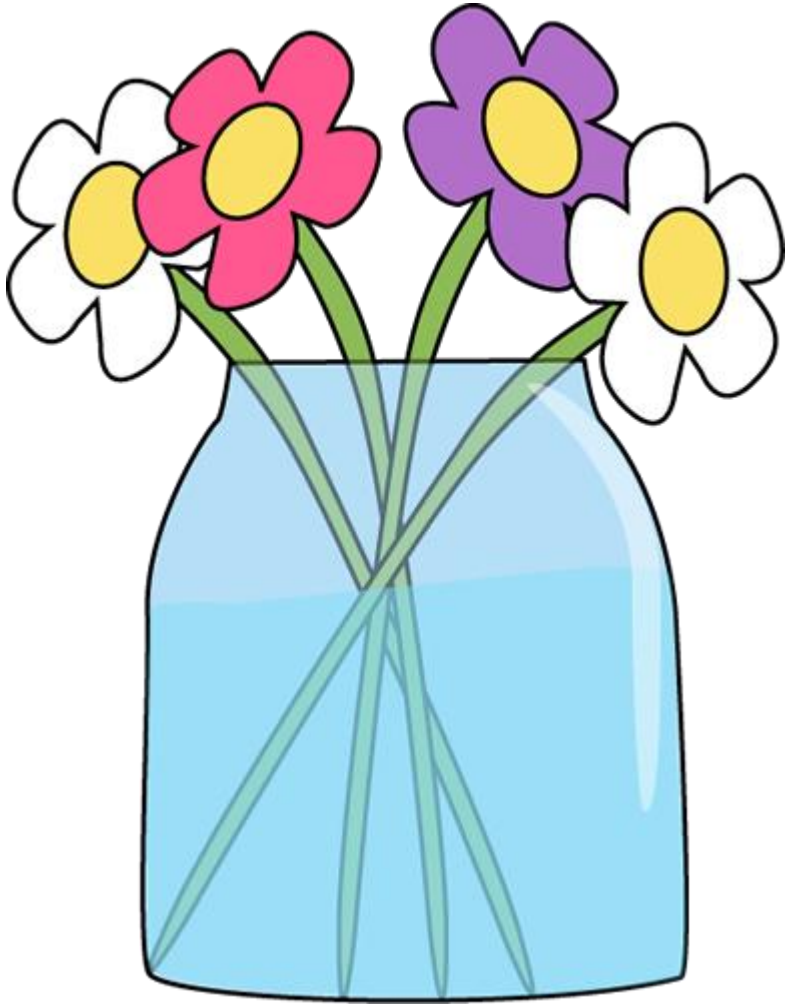

avant 4

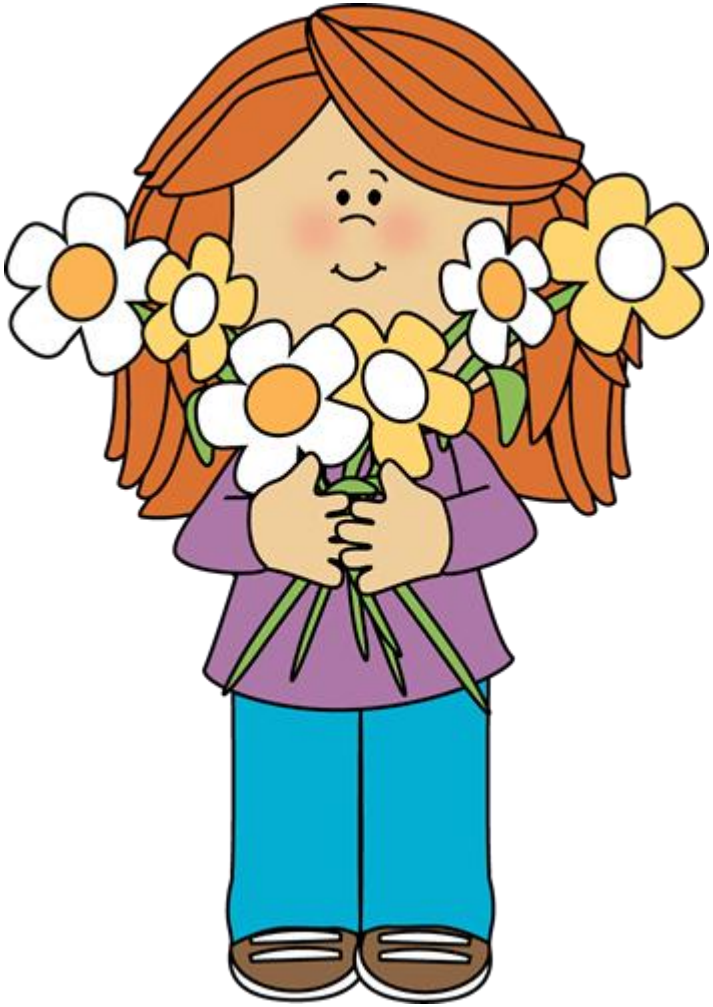

Jeanne + 6

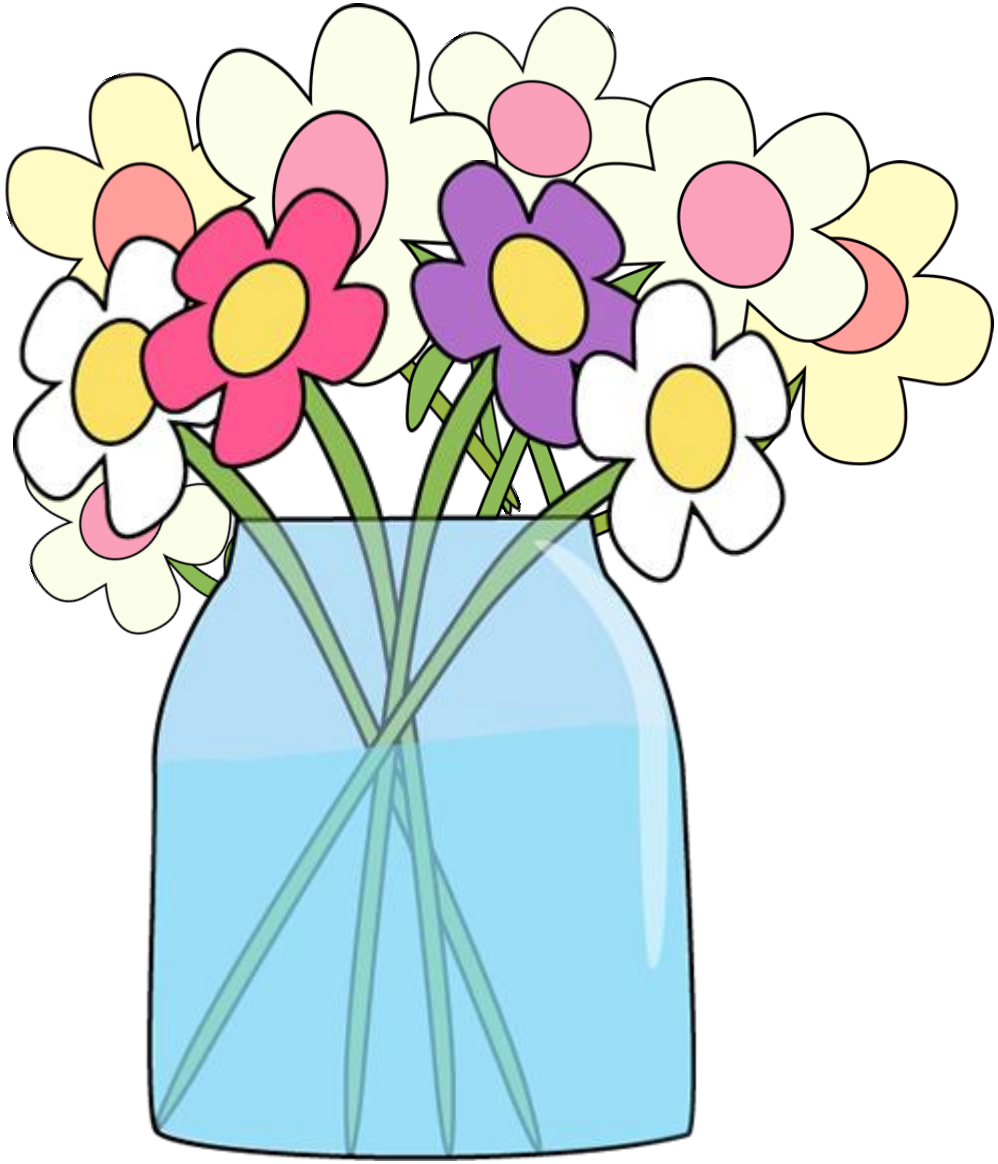

$$4 + 6 = 10$$

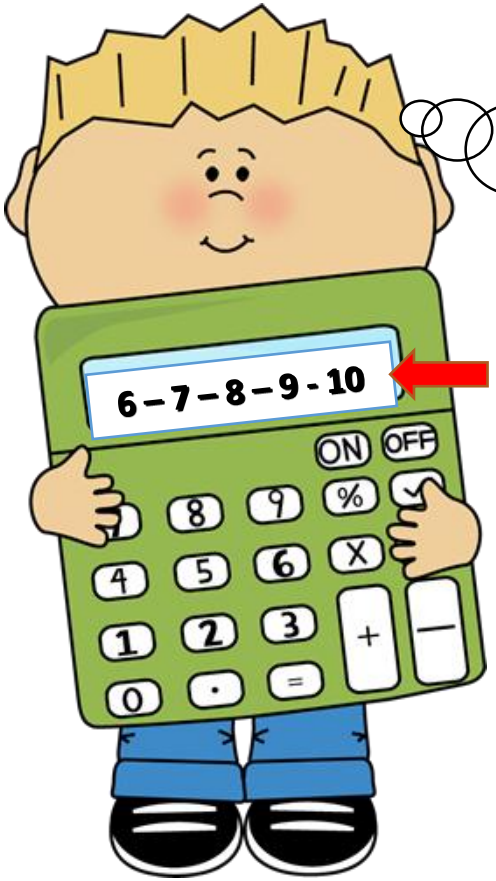

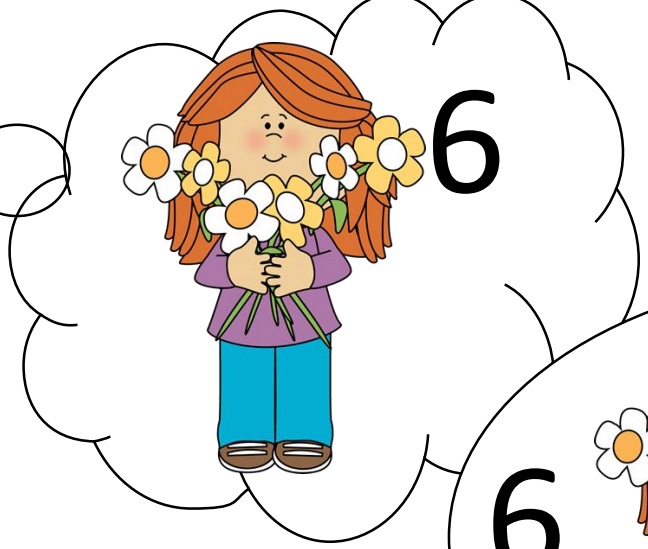

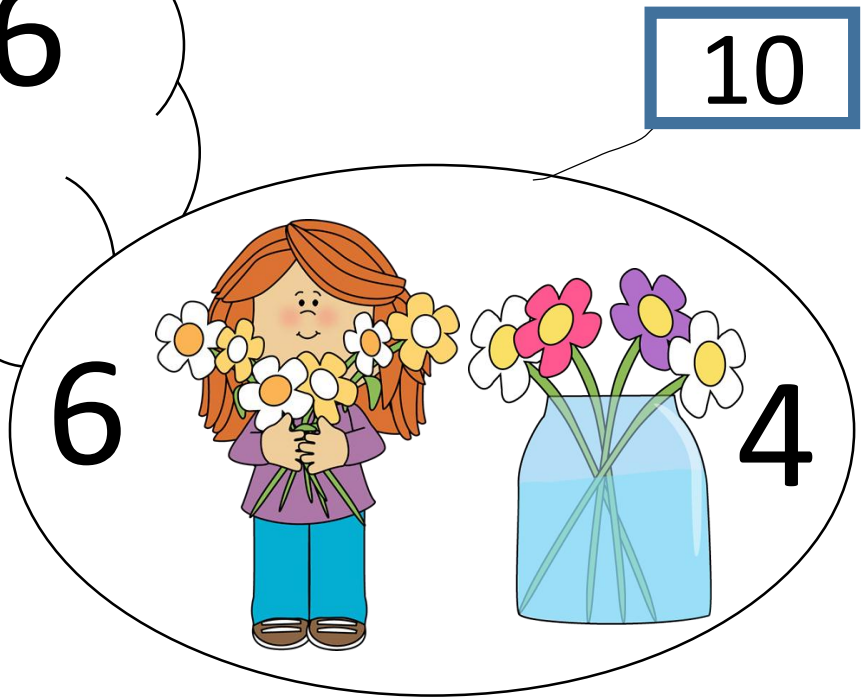

+ 4

3	4	5	6	7	8	9	10	11	12	13	14	15	16	17

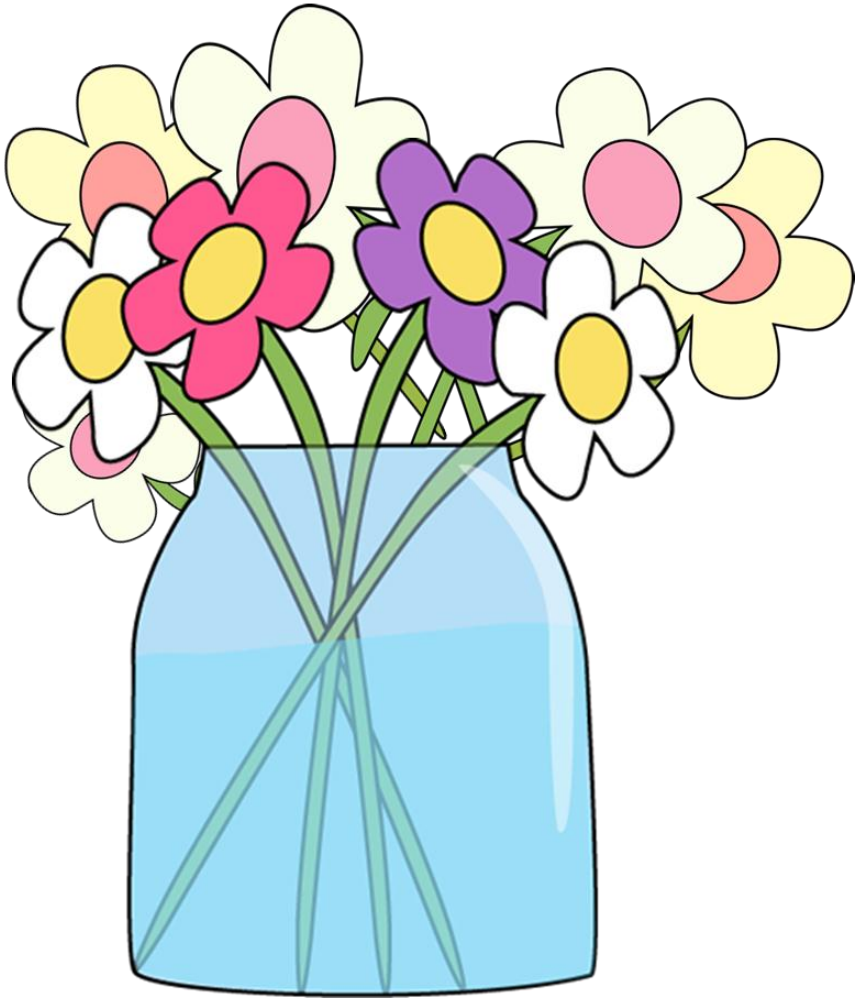

Maman a maintenant 10 fleurs dans son bouquet.