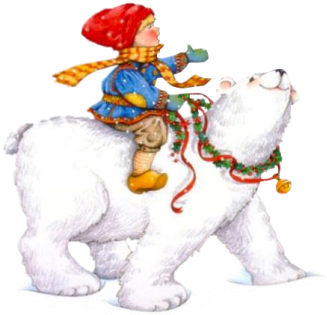

Trouve l'addition et la multiplication !

...+...+...+... = ...

...X... = ...

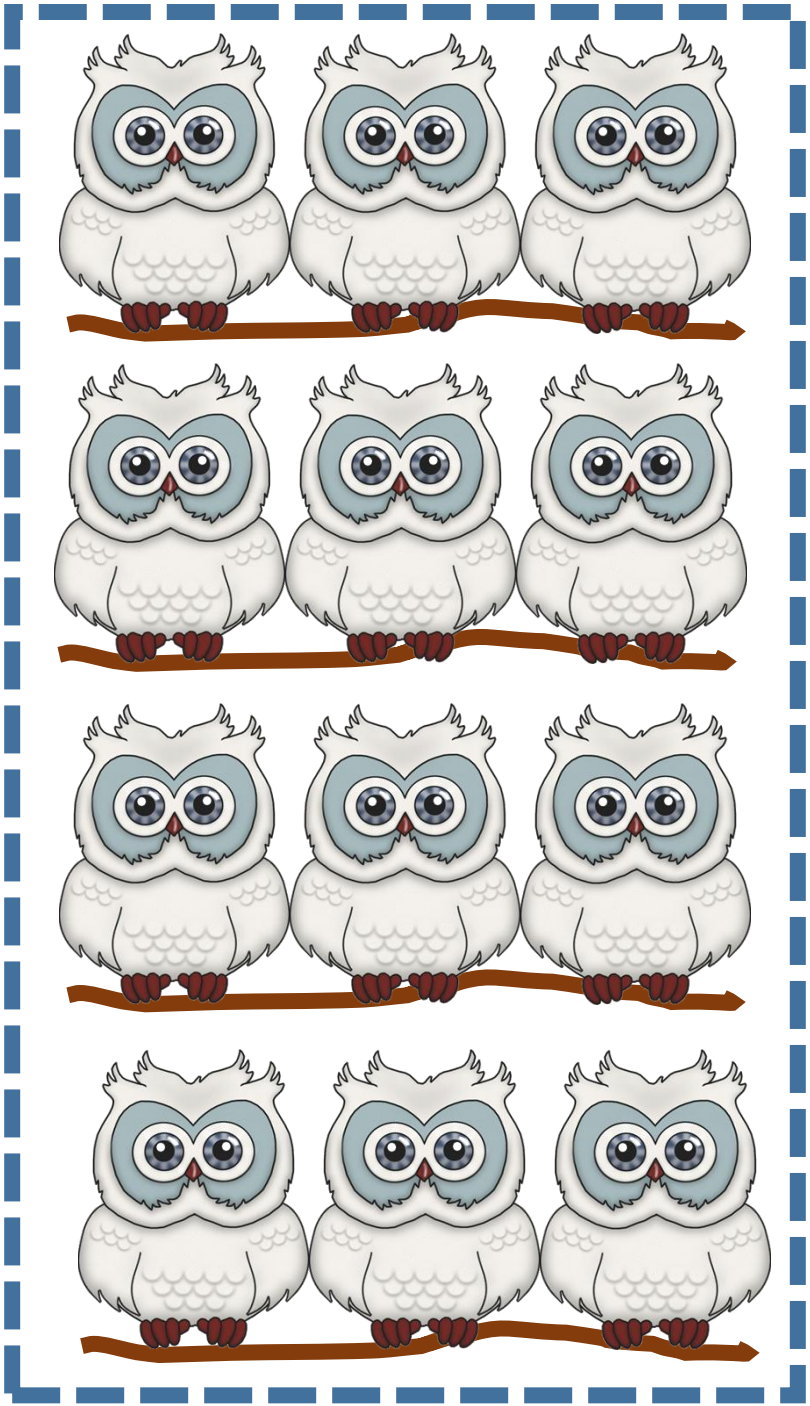

ReCreatisse.com

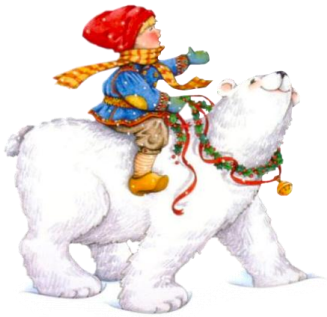

Trouve l'addition et la multiplication !

$$3 + 3 + 3 + 3 = 12$$

$$4 \times 3 = 12$$

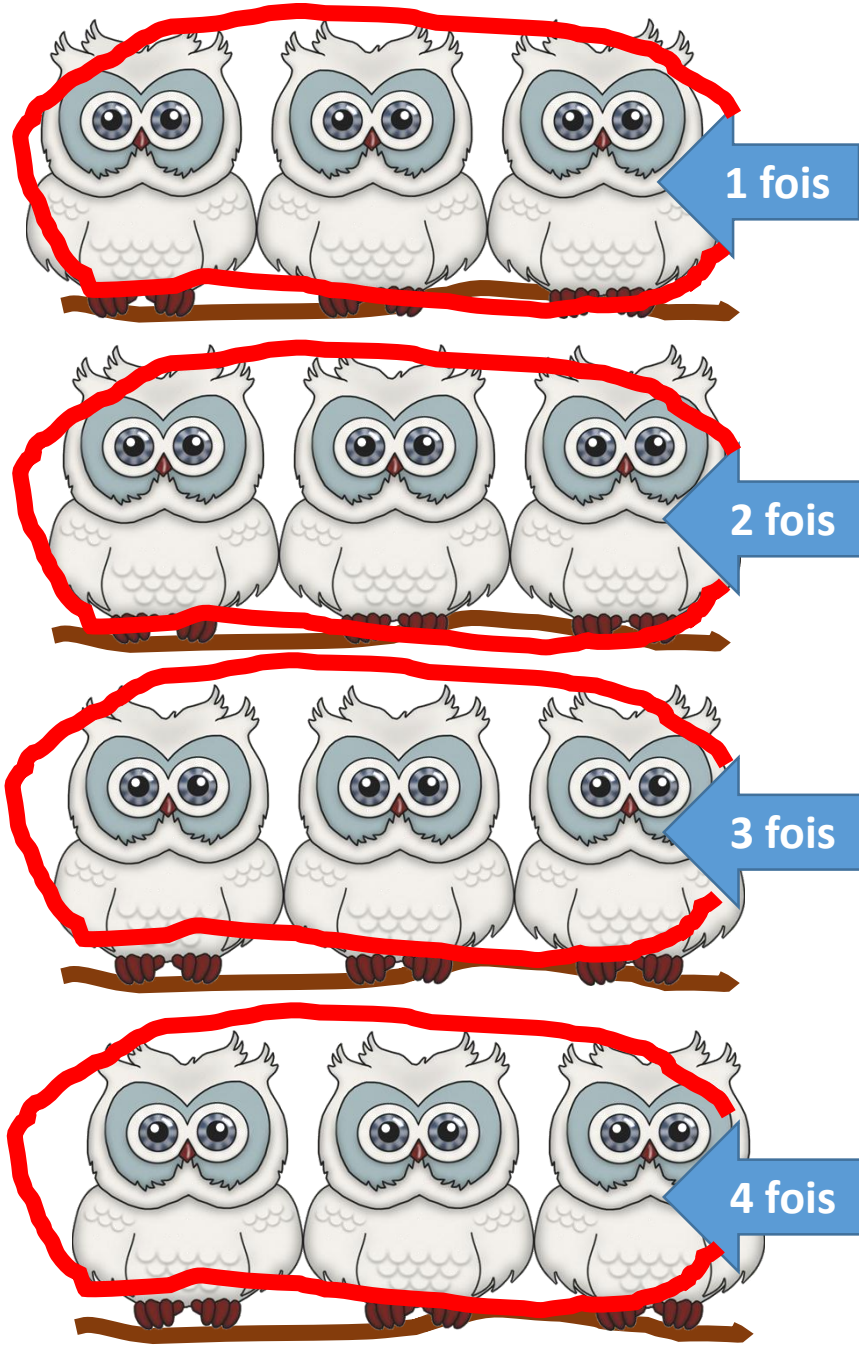

ReCreatisse.com

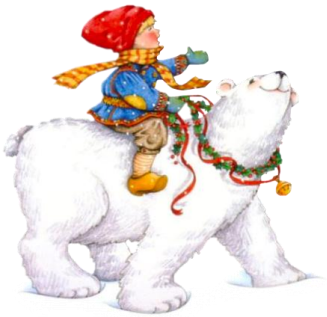

Trouve l'addition et la multiplication !

...+...+...+... = ...

...X... = ...

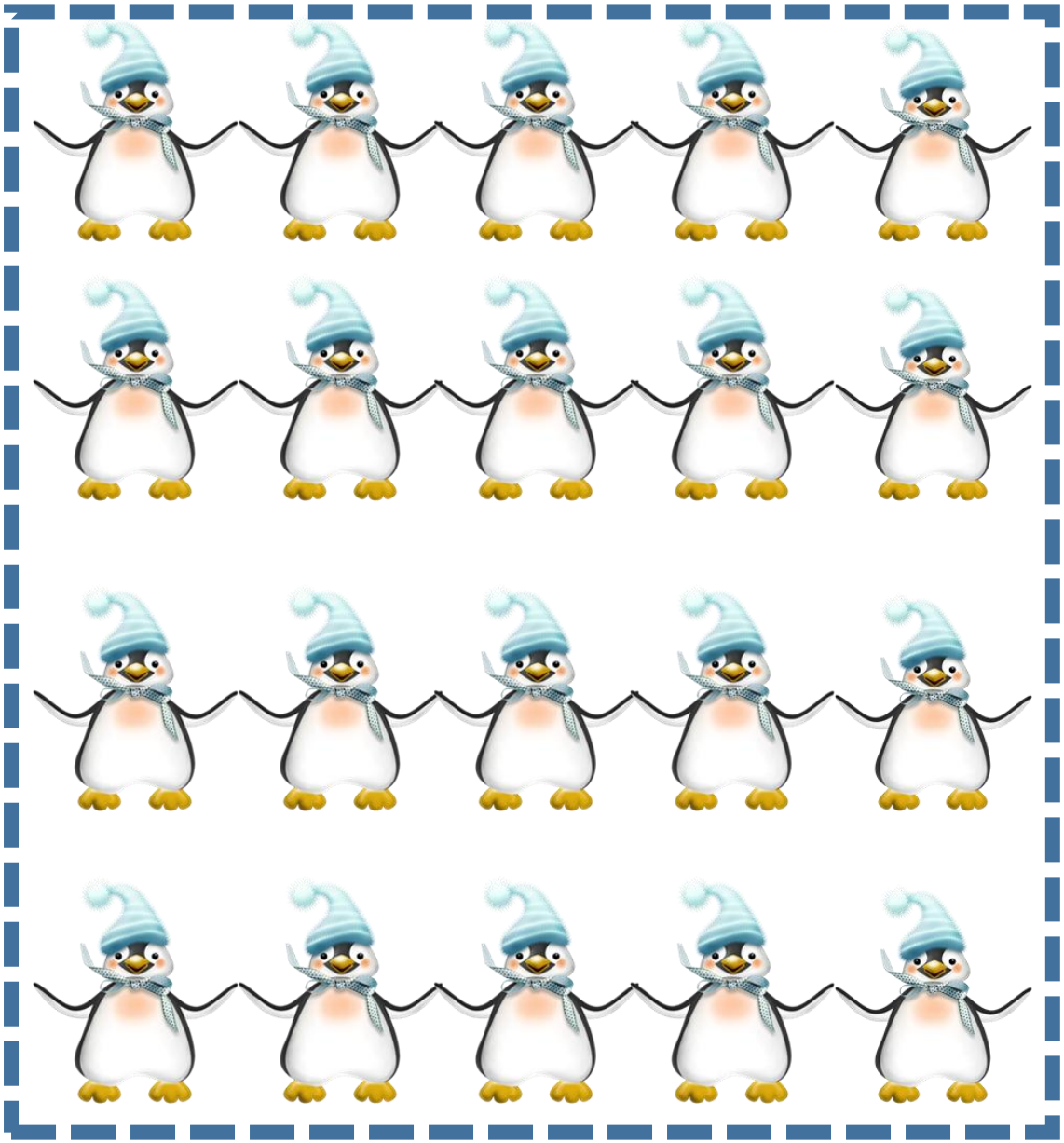

ReCreatisse.com

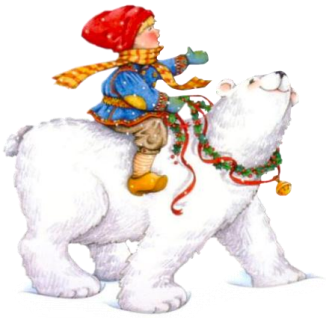

Trouve l'addition et la multiplication !

5 + 5 + 5 + 5 = 20

4 x 5 = 20

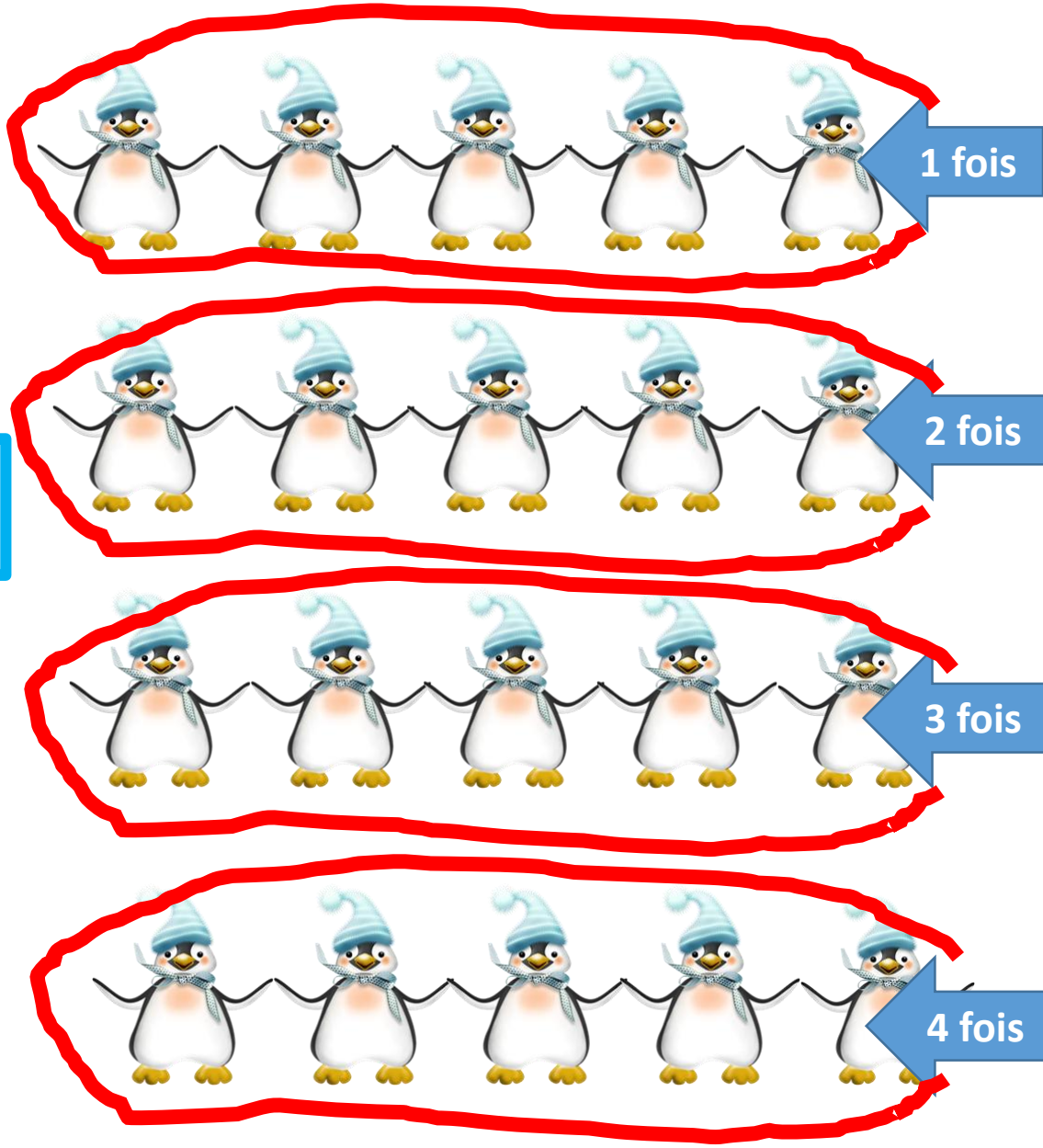

ReCreatisse.com

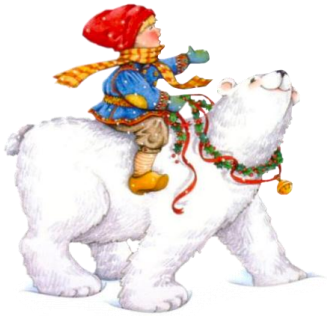

Trouve l'addition et la multiplication !

... + ... + ... = ...

...X... = ...

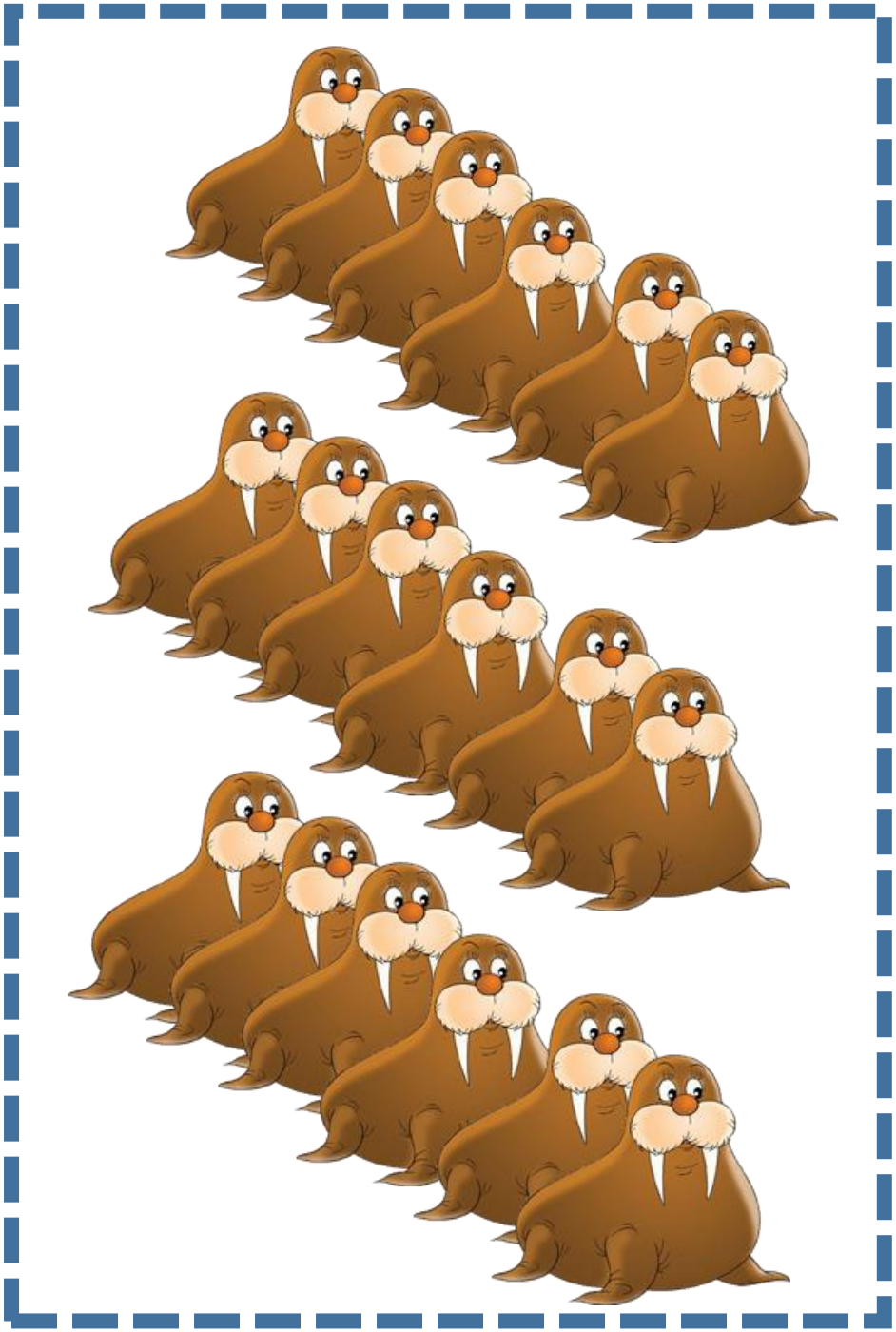

ReCreatisse.com

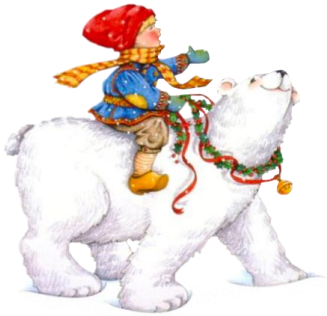

Trouve l'addition et la multiplication !

$$6 + 6 + 6 = 18$$

$$3 \times 6 = 18$$

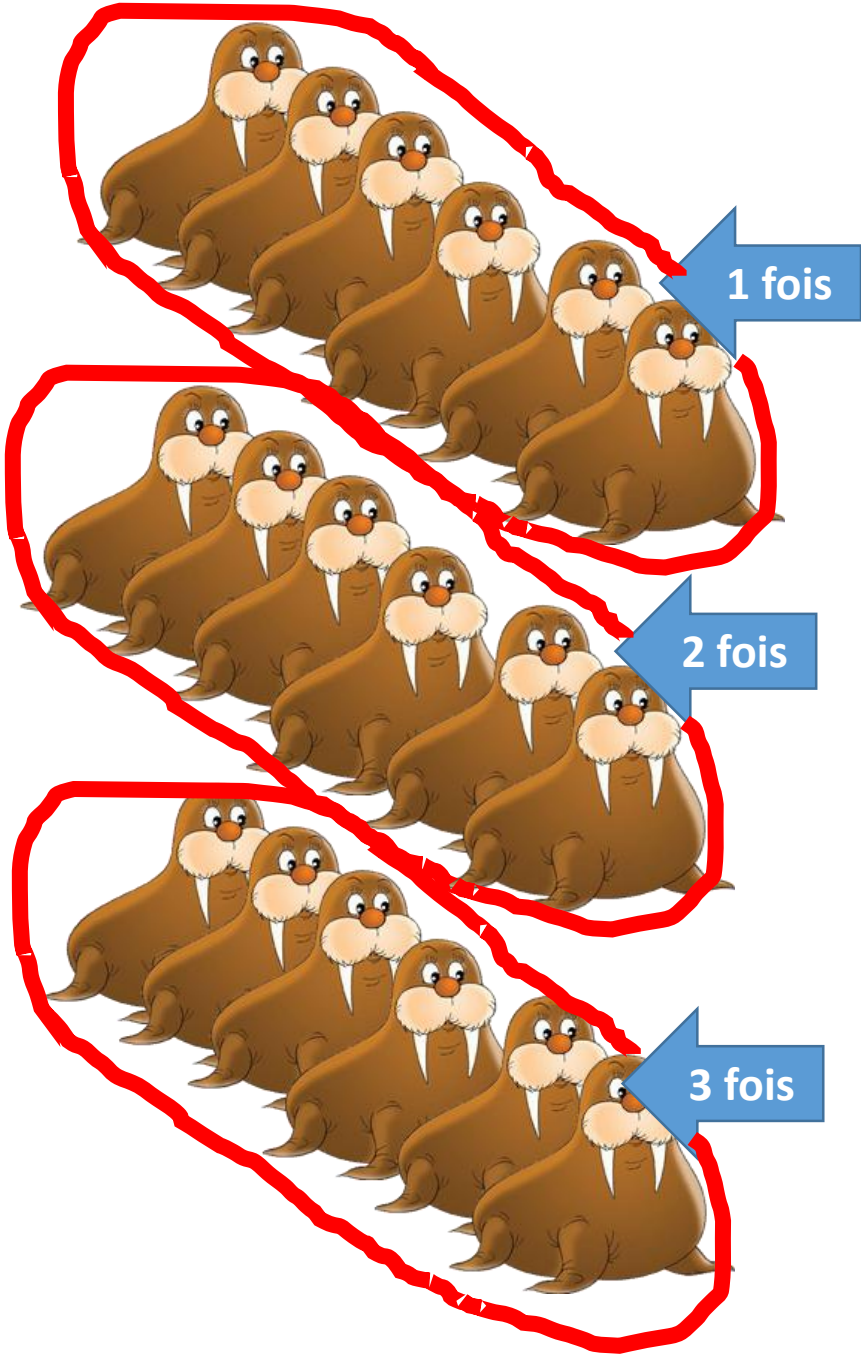

ReCreatisse.com

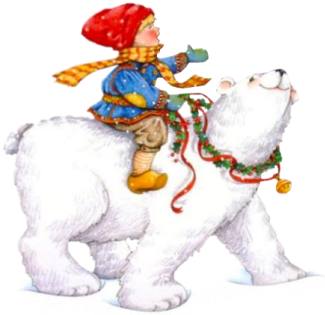

Trouve l'addition et la multiplication !

...+...+...+...+... = ...

...X... = ...

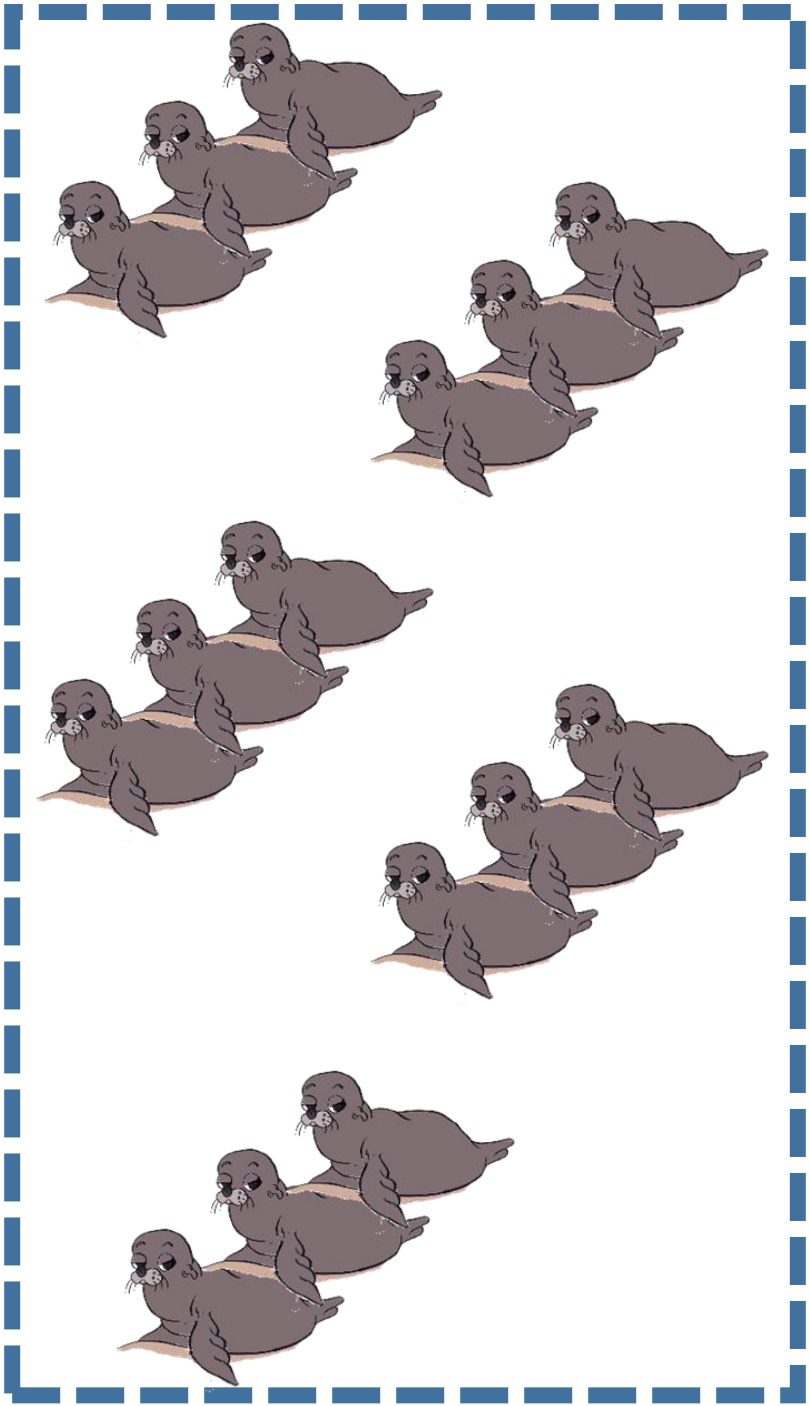

ReCreatisse.com

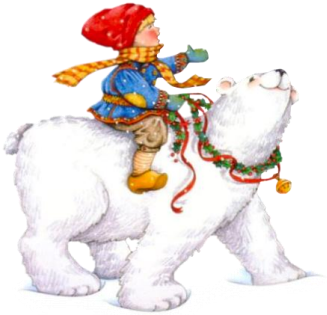

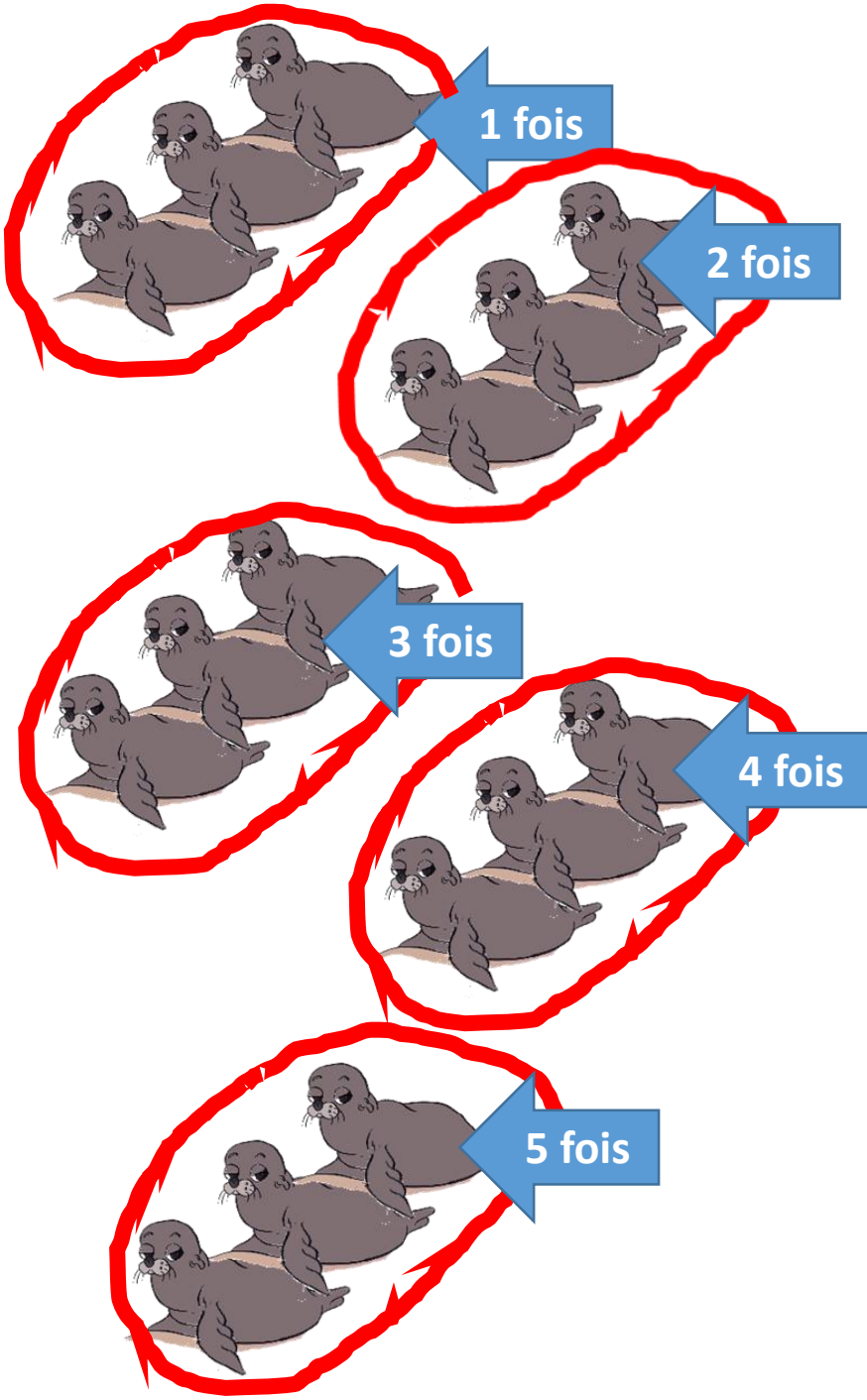

Trouve l'addition et la multiplication !

$$3 + 3 + 3 + 3 + 3 = 15$$

$$5 \times 3 = 15$$

ReCreatisse.com